Name: Key Date:_____ Hour:_____

Practice quiz on volume and surface area. You may use a calculator but be sure to SHOW ALL OF YOUR WORK! HONORS

Find the **VOLUME** of each figure.

1.

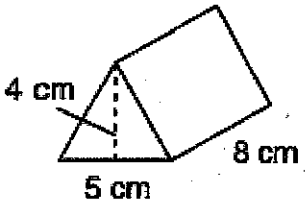

80 cm³

4.5÷2.8

2.

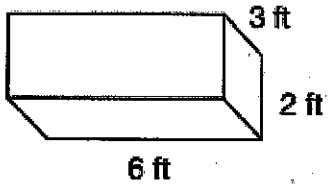

36 ft³

6·3.2=36

3.

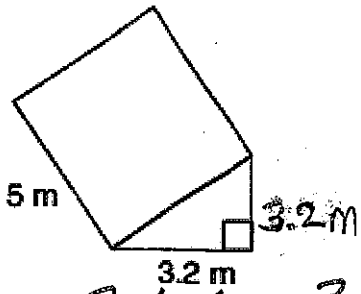

25.6 m³

3.2·3.2÷2.5

4.

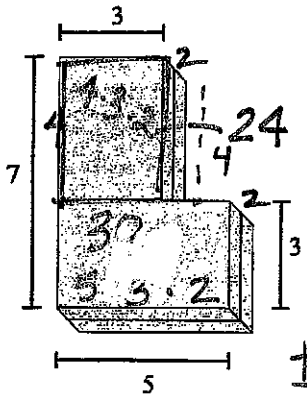

24

30

5·3·2

36
+24

54 units³

5.

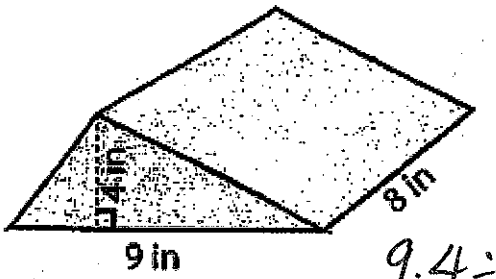

9.4÷2.8

144 in³

6.

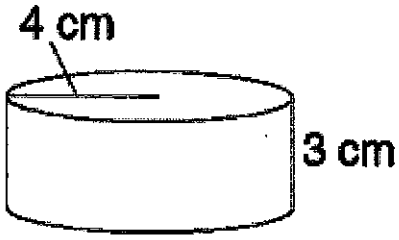

4²·3.14·3

150.72 cm³

7.

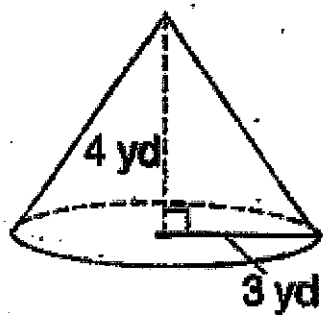

3²·3.14·4÷3

37.68 yd³

8.

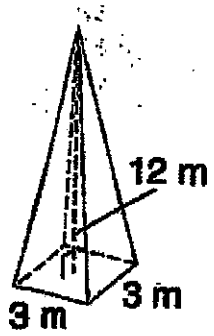

$36\ m^3$

$3 \cdot 3 \cdot 12 \div 3$

9.

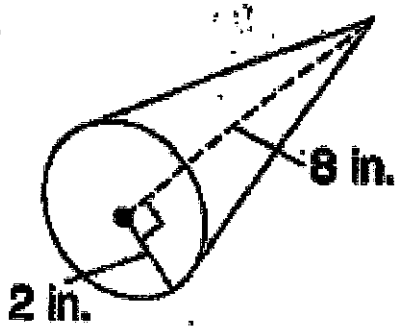

$33.49\ in^3$

$2^2 \cdot 3.14 \cdot 8 \div 3$

10.

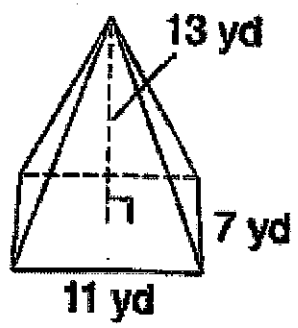

$333.7\ yd^3$

$11 \cdot 7 \cdot 13 \div 3$

11.

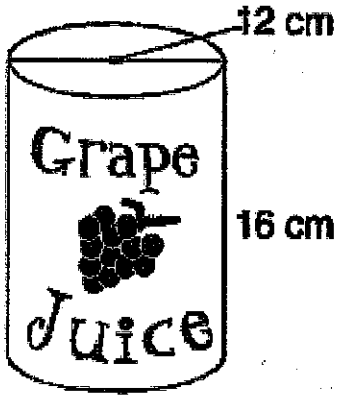

A juice can is shaped like a cylinder. It is 12 centimeters wide and 16 centimeters tall. Find its volume to the nearest whole number. Use 3.14 for π.

$1{,}808.64\ cm^3$

$6^2 \cdot 3.14 \cdot 16$

Find the **SURFACE AREA** of the following figures.

12.

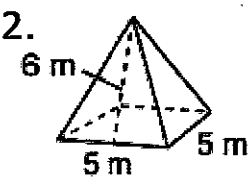

Base: $5 \cdot 5$ = 25

Sides: $6 \cdot 5 \div 2 = 15$ x4 = 60

Total Surface area = $85\ m^2$

13.

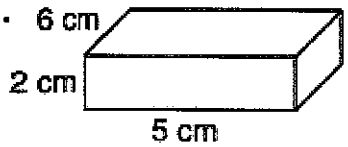

Front: $2 \cdot 5 = 10$ x2 = 20

Top: $5 \cdot 6 = 30$ x2 = 60

Side: $2 \cdot 6 = 12$ x2 = 24

Total Surface Area = $104\ cm^2$

1.

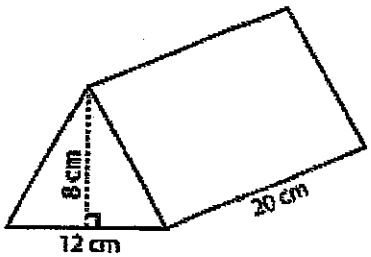

Base: $12 \cdot 8 \div 2 = 48$ x2 = 96

Side: $12 \cdot 20 = 240$ x3 = 720

Total Surface Area = 816 cm^2

15.

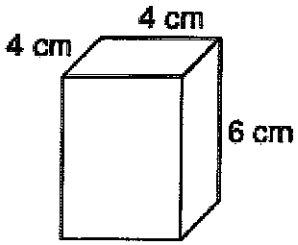

Front: $6 \cdot 4 = 24$ x2 = 48

Top: $4 \cdot 4 = 16$ x2 = 32

Side: $6 \cdot 4 = 24$ x2 = 48

Total Surface Area = 128 cm^2

16.

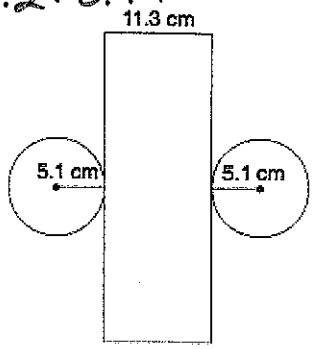

Rectangle: $11.3 \cdot 32.028 = 361.9$

$C = 10.2 \cdot 3.14$

Circle: $5.1^2 \cdot 3.14$ x2 = 163.3

Total Area: 525.2 cm^2

17.

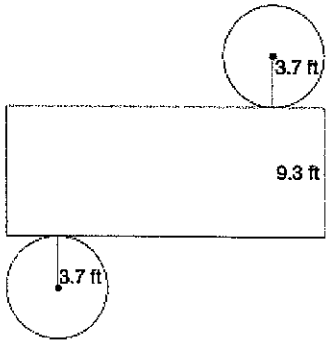

Rectangle: $23.236 \cdot 9.3 = 216.0948$

Circle: $3.7^2 \cdot 3.14$ x2 = 85.9732

Total Area: 302.1 ft^2

$7.4 \cdot 3.14$